Nombre ..... Fecha .....

Escribe la hora digital debajo de cada reloj (fácil).

a)

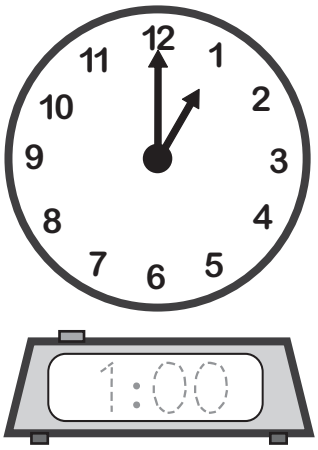

b)

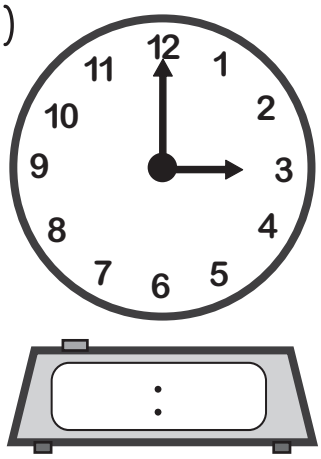

c)

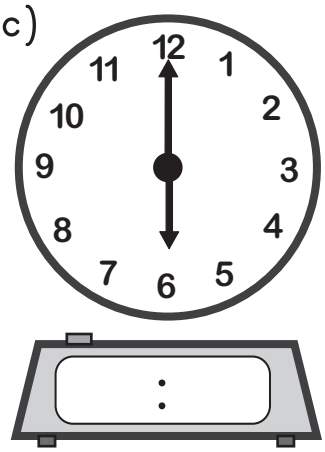

d)

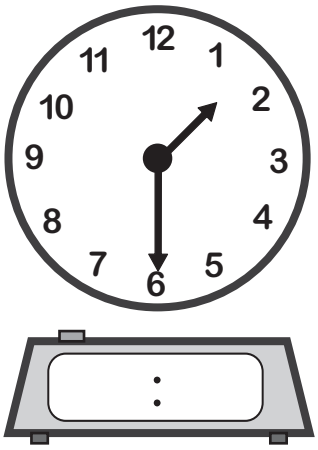

e)

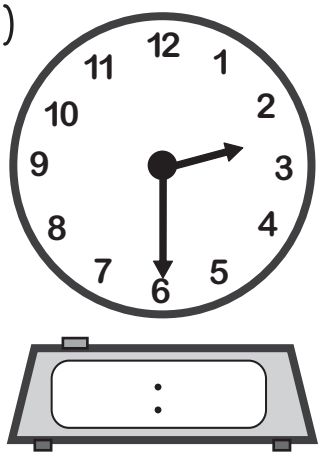

f)

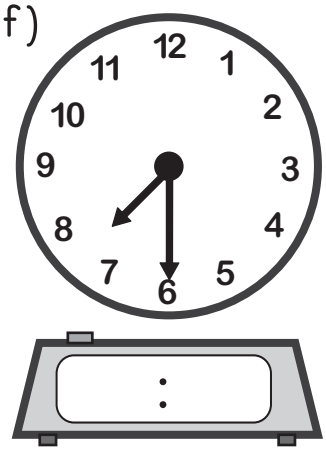

g)

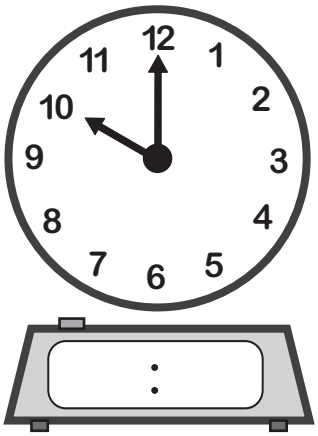

h)

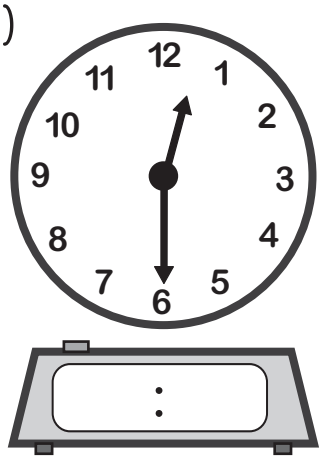

i)

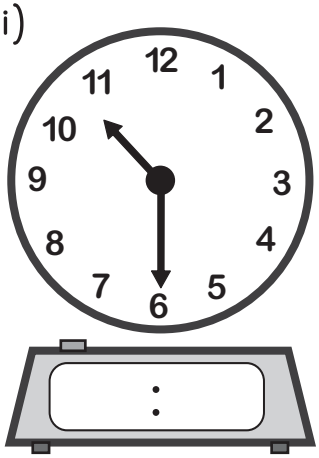

a) 1:00 b) 3:00 c) 6:00 d) 1:30 e) 2:30 f) 7:30 g) 10:00 h) 12:30 i) 10:30

© PIPOCLUB.com

Name ..... Date .....

Write the time shown on the clock (easy).

a)

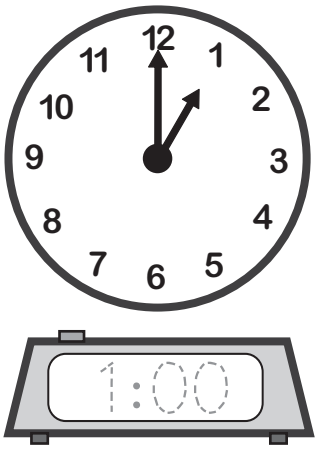

b)

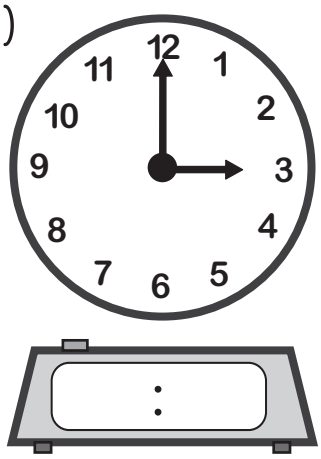

c)

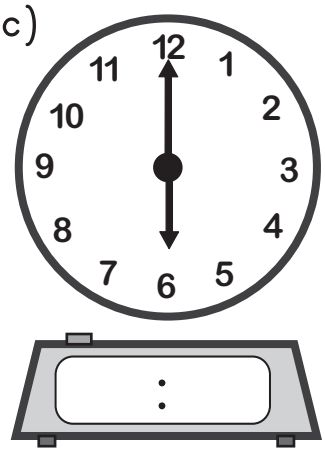

d)

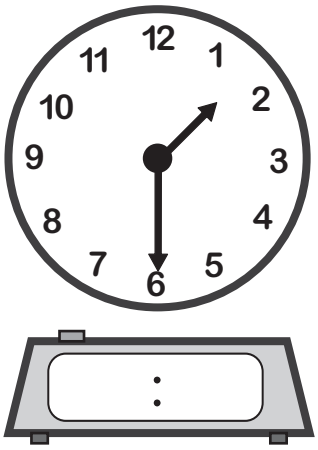

e)

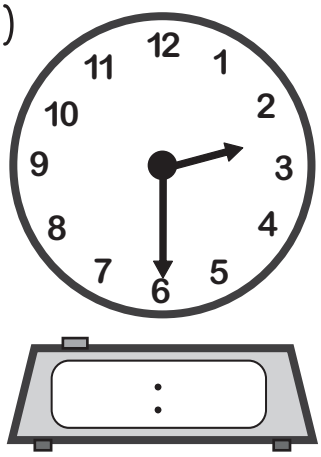

f)

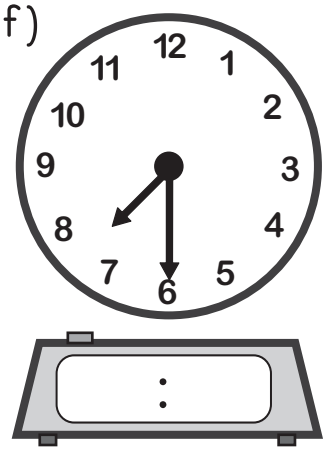

g)

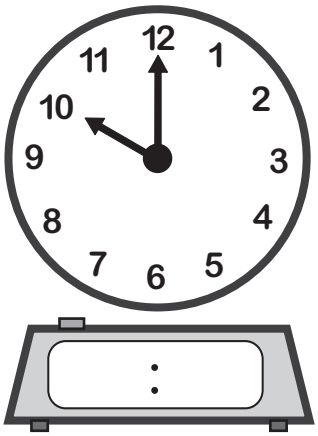

h)

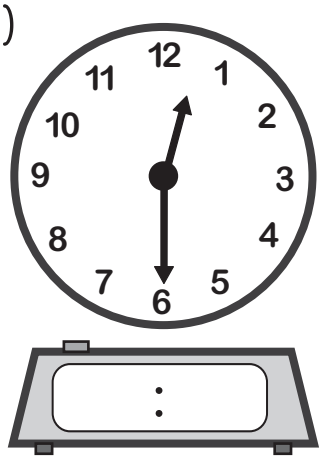

i)

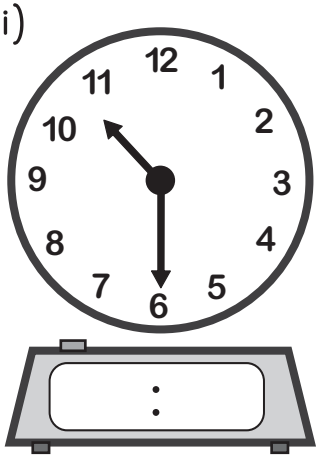

a) 1:00 b) 3:00 c) 6:00 d) 1:30 e) 2:30 f) 7:30 g) 10:00 h) 12:30 i) 10:30

© PIPOCLUB.com